Name: Mathematics Homework 5

See if you can answer the following questions:

1.

| | | | | | |
|---|---|---|---|---|---|
| | | | | | |

Smallest Largest

23 20.3 2.03 2.3

203 0.23

2.

Write one thousand, two hundred and nine point six five in figures.

3.

Calculate 3.75 + 12.3 + 100.035

Show your working and put your answer in the box on the right.

4.

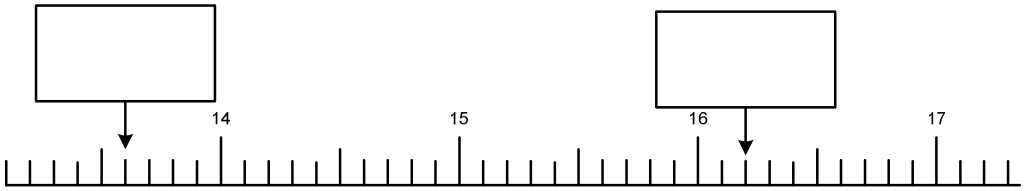

Write the numbers, as decimals, indicated by the arrows.

5.

Casey travelled 23.4 miles to visit her uncle. She then went to her aunt's house 16.7 miles away. Finally, she returned home using the same route she had taken when going out. How far did she travel?

Show your working and put your answer in the box on the right.

6.

Shahid delivered four pizzas. The first two cost £5.95 each and the third one cost £4.65. The final pizza cost £8.20. How much money did Shahid need to collect altogether?

£

Show your working and put your answer in the box on the right.

7.

Ian thinks that this number is six hundred point seven two. Is he correct? Why?

607.2

8.

Draw a line pairing up the numbers that add up to make 10.

| | |
|---|---|
| | 6.75 |
| 8.1 | |
| | 4.3 |
| 6.7 | 1.9 |
| | 7.75 |
| 3.25 | |
| | 5.75 |
| 5.25 | |
| | 4.75 |

9.

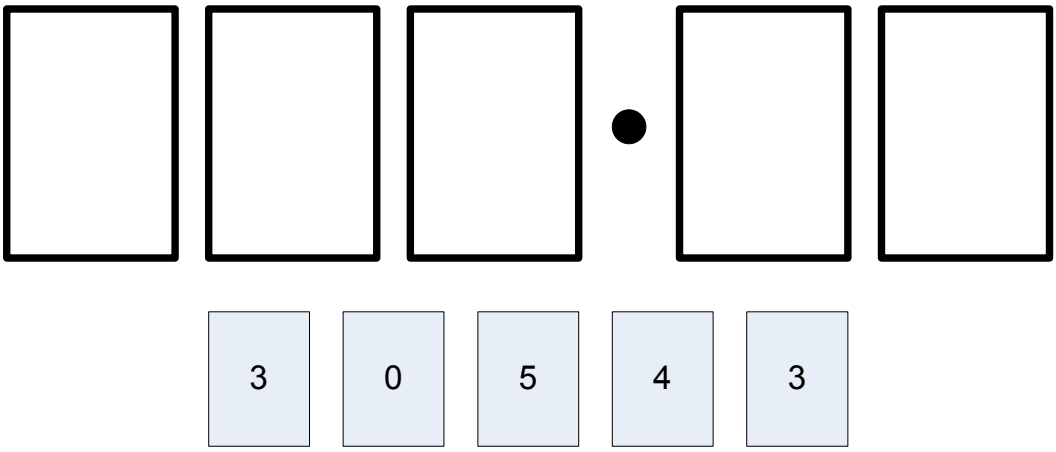

Choose which box to put each digit in to make the closest number to **500** that you can make. You must use all the digits. You can only use each digit the number of times it appears on the cards at the bottom.

10.

Write 304.27 in words